MATHSDIY

GCSE TOPIC BOOKLET
FREQUENCY POLYGONS

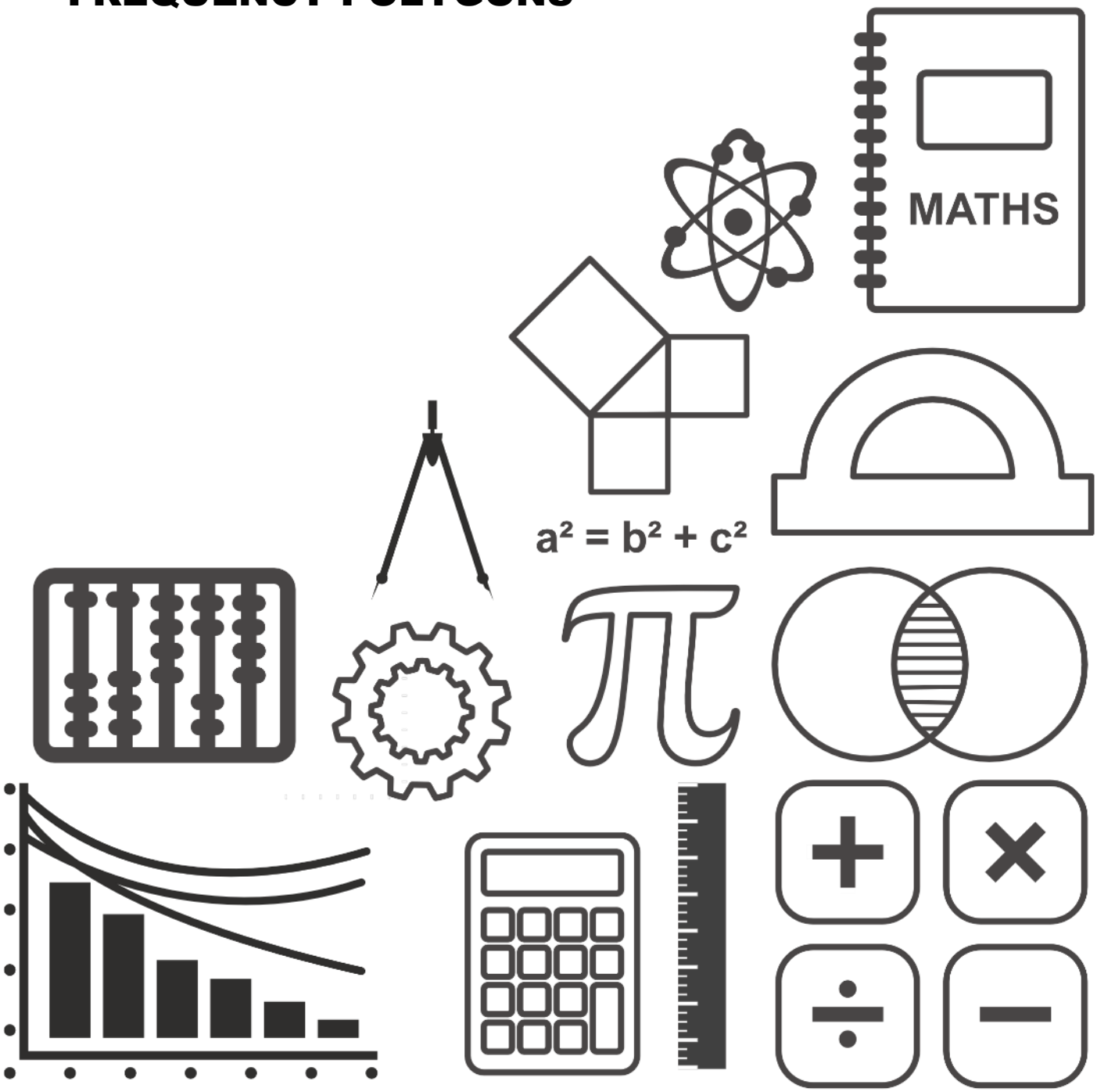

1. The heights of 100 trees were measured. The table below shows a grouped frequency distribution of the results.

Height, h	$100 < h \leqslant 200$	$200 < h \leqslant 300$	$300 < h \leqslant 400$	$400 < h \leqslant 500$	$500 < h \leqslant 600$
Frequency	6	20	34	30	10

On the graph paper below, draw a frequency polygon to show this data.

[2]

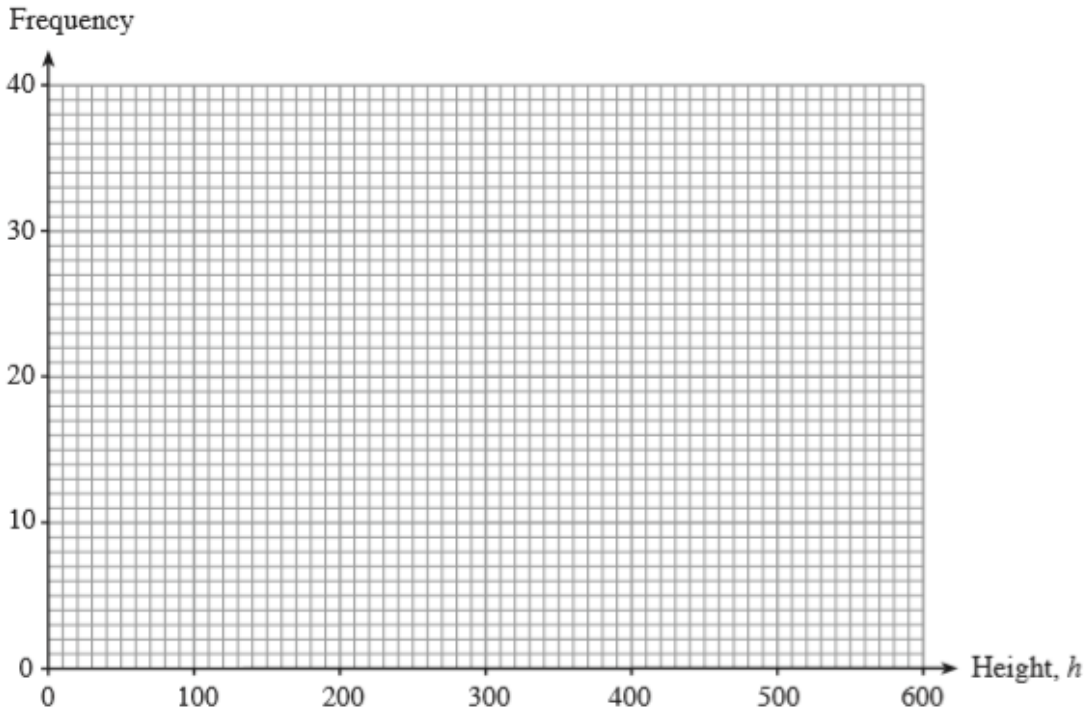

2. The number of words in each of 100 sentences in a book was counted. The table shows a grouped frequency distribution of the results.

Number of words (w)	$3 \leqslant w \leqslant 7$	$8 \leqslant w \leqslant 12$	$13 \leqslant w \leqslant 17$	$18 \leqslant w \leqslant 22$	$23 \leqslant w \leqslant 27$
Frequency	13	23	34	18	12

On the graph paper below, draw a frequency polygon to show this data.

[3]

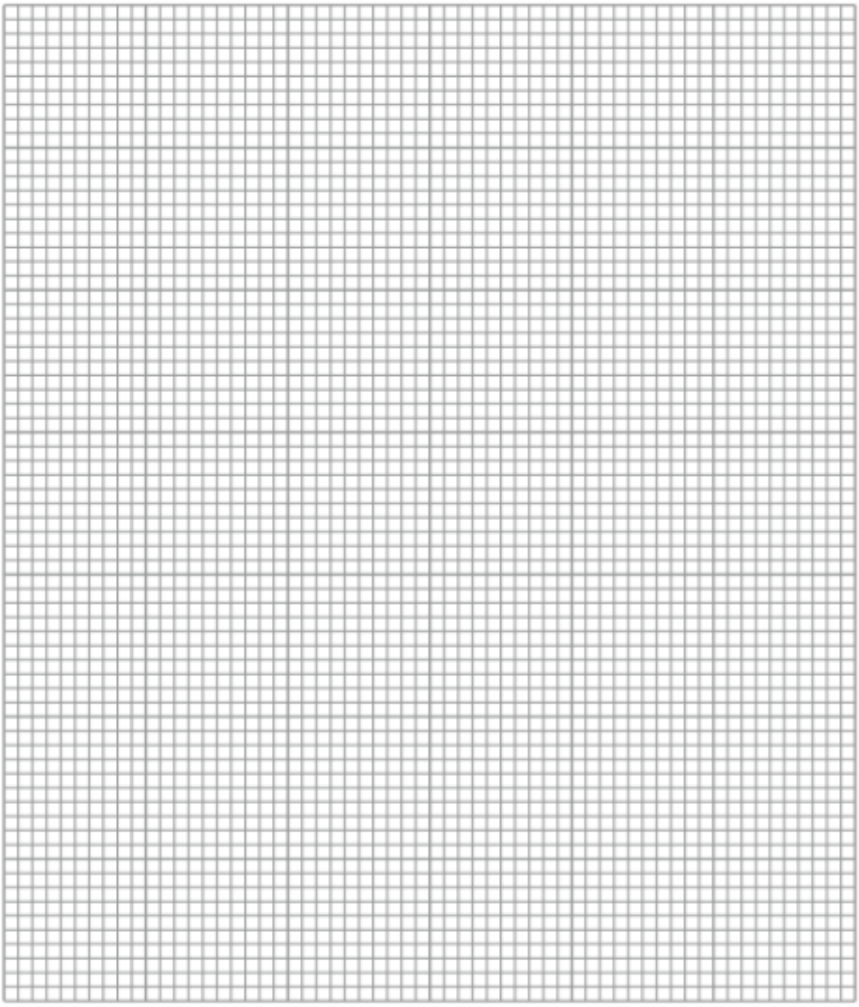

3. The heights of 70 children were measured in centimetres. The table below shows a grouped frequency distribution of the results.

Height, h cm	$100 < h \leqslant 110$	$110 < h \leqslant 120$	$120 < h \leqslant 130$	$130 < h \leqslant 140$	$140 < h \leqslant 150$
Frequency	4	10	18	30	8

(a) On the graph paper below, draw a frequency polygon to show this data.

[2]

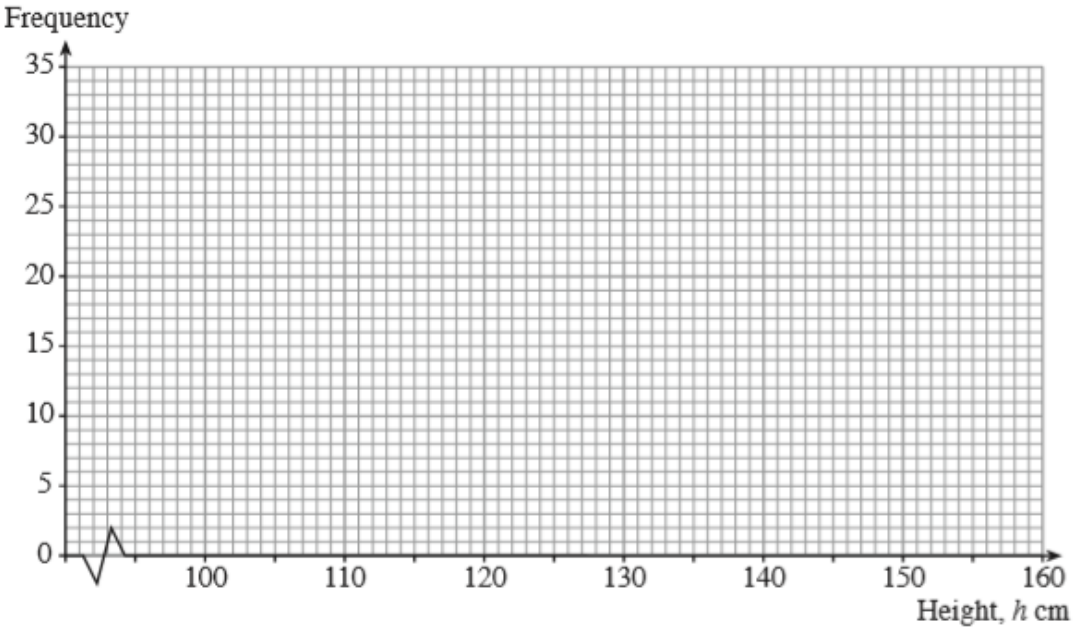

(b) State which class interval contains the median.

.....

[1]

4.

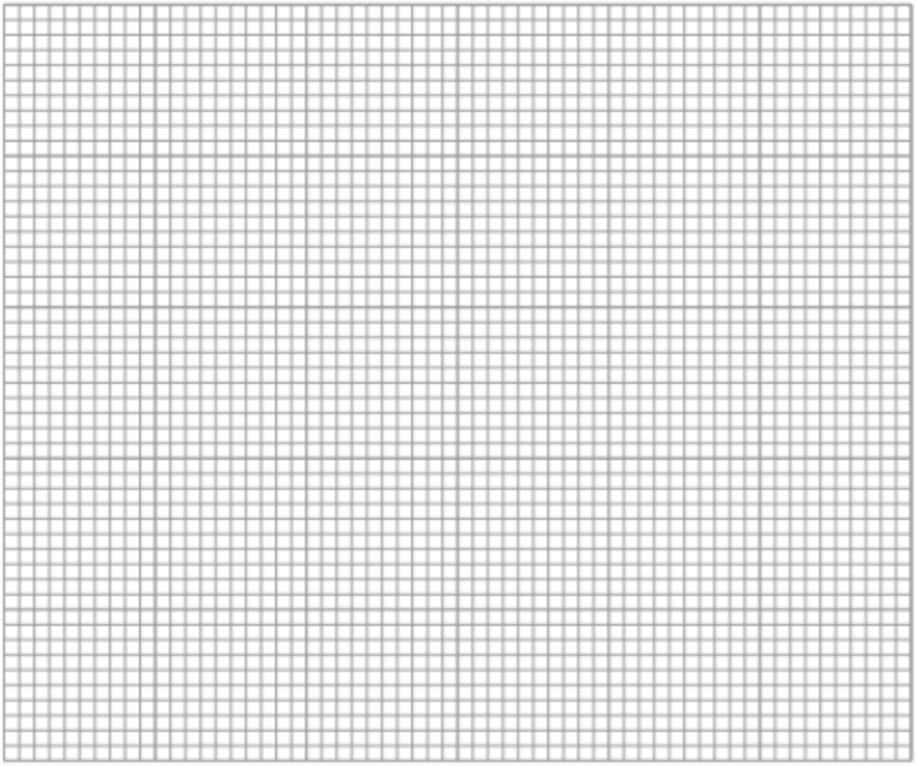

The number of matches per box in each of 100 boxes was counted.
The table below shows a summary of the results.

Number of matches per box	Number of boxes
20 to 28	13
29 to 37	32
38 to 46	28
47 to 55	27

On the graph paper below, draw a grouped frequency polygon to show the distribution of the number of matches in a box.

[3]

Which is the modal group for the number of matches per box?

.....

[1]

5. The arm lengths of 120 children were measured to the nearest cm.
The table gives the grouped frequency distribution for the arm lengths of these 120 children.

Arm length (cm)	41 - 45	46 - 50	51 - 55	56 - 60	61 - 65
Number of children	10	20	22	48	20

(a) On the graph paper below, draw a frequency polygon to show this data.

[2]

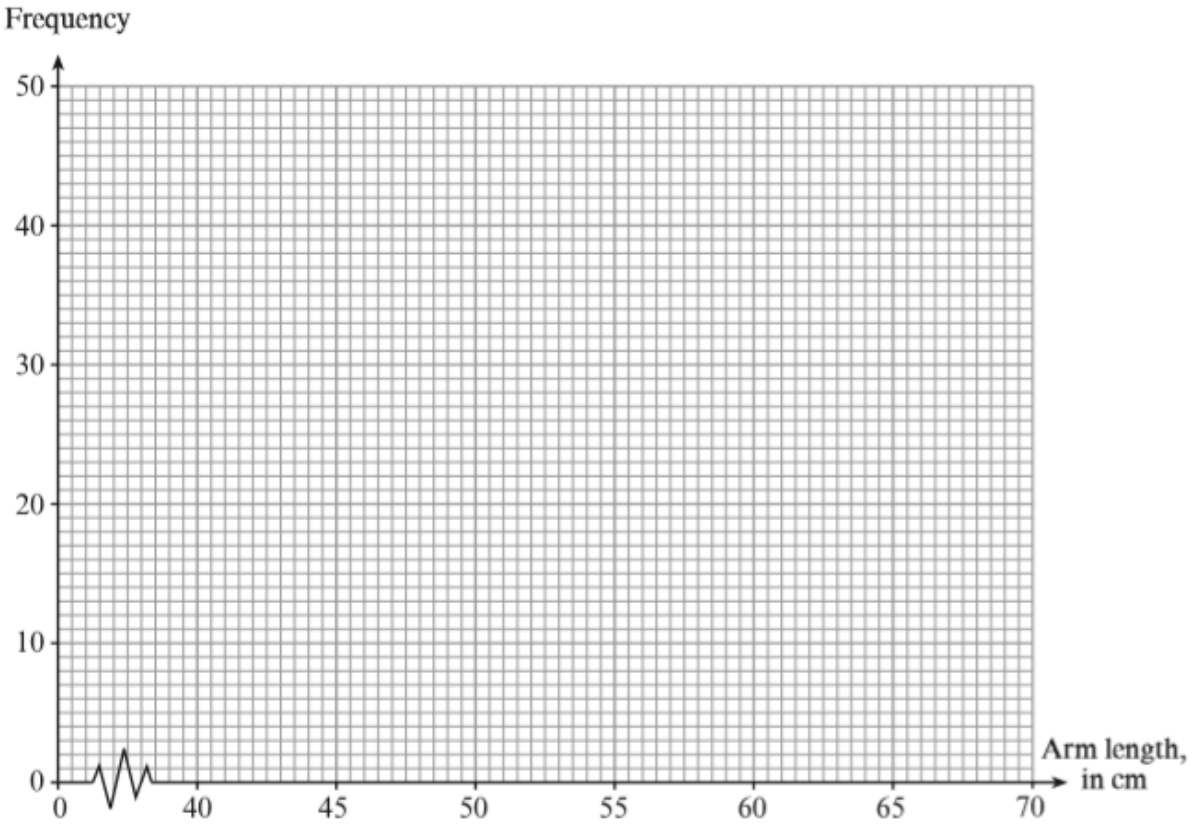

(b) State which class interval contains the median.

.....

[1]

6. The marks obtained in a test taken by 60 children were recorded.
The table shows a grouped frequency distribution of the results.

Mark	1 to 5	6 to 10	11 to 15	16 to 20	21 to 25
Frequency	4	10	30	14	2

On the graph paper below, draw a frequency polygon to show the data.

[2]

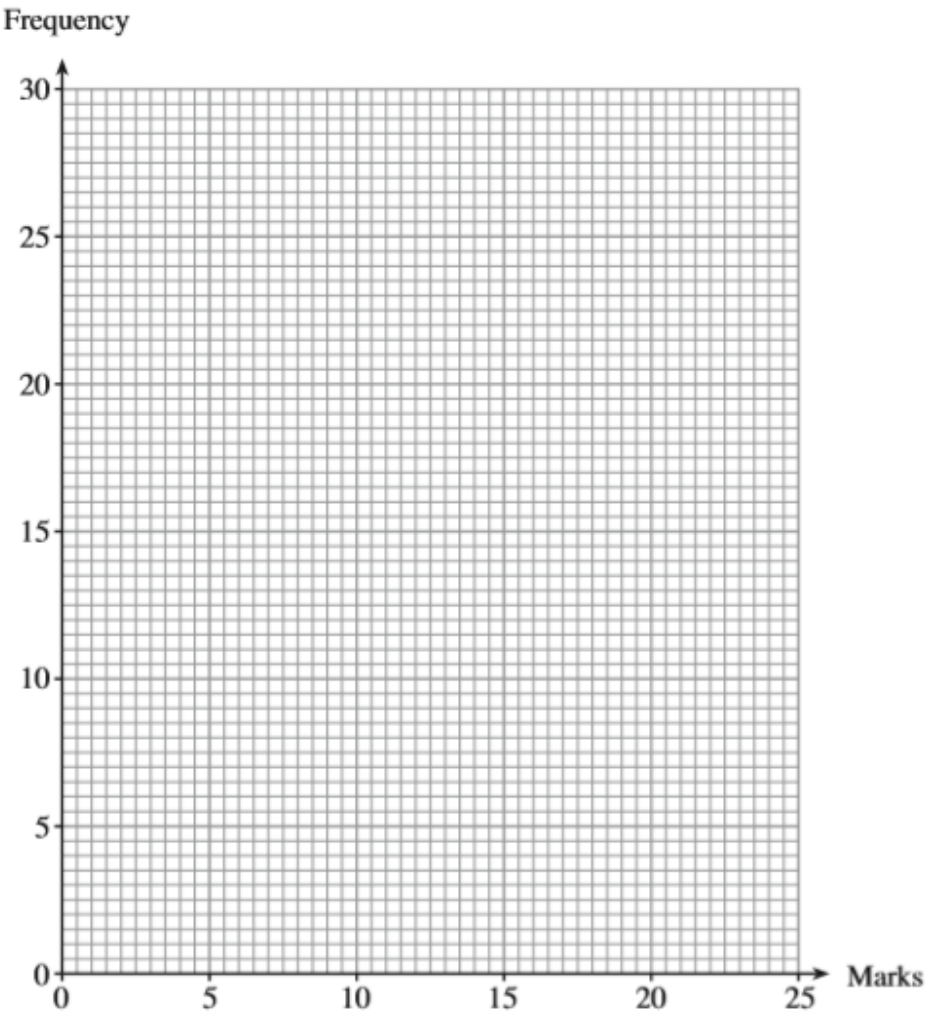

State which class interval contains the median.

.....

[1]

7. A timekeeper recorded the time taken by each of 50 runners to complete a race. The table below shows a summary of the results.

Time taken (t minutes)	Frequency
$10 < t \leqslant 20$	3
$20 < t \leqslant 30$	21
$30 < t \leqslant 40$	19
$40 < t \leqslant 50$	7

(i)

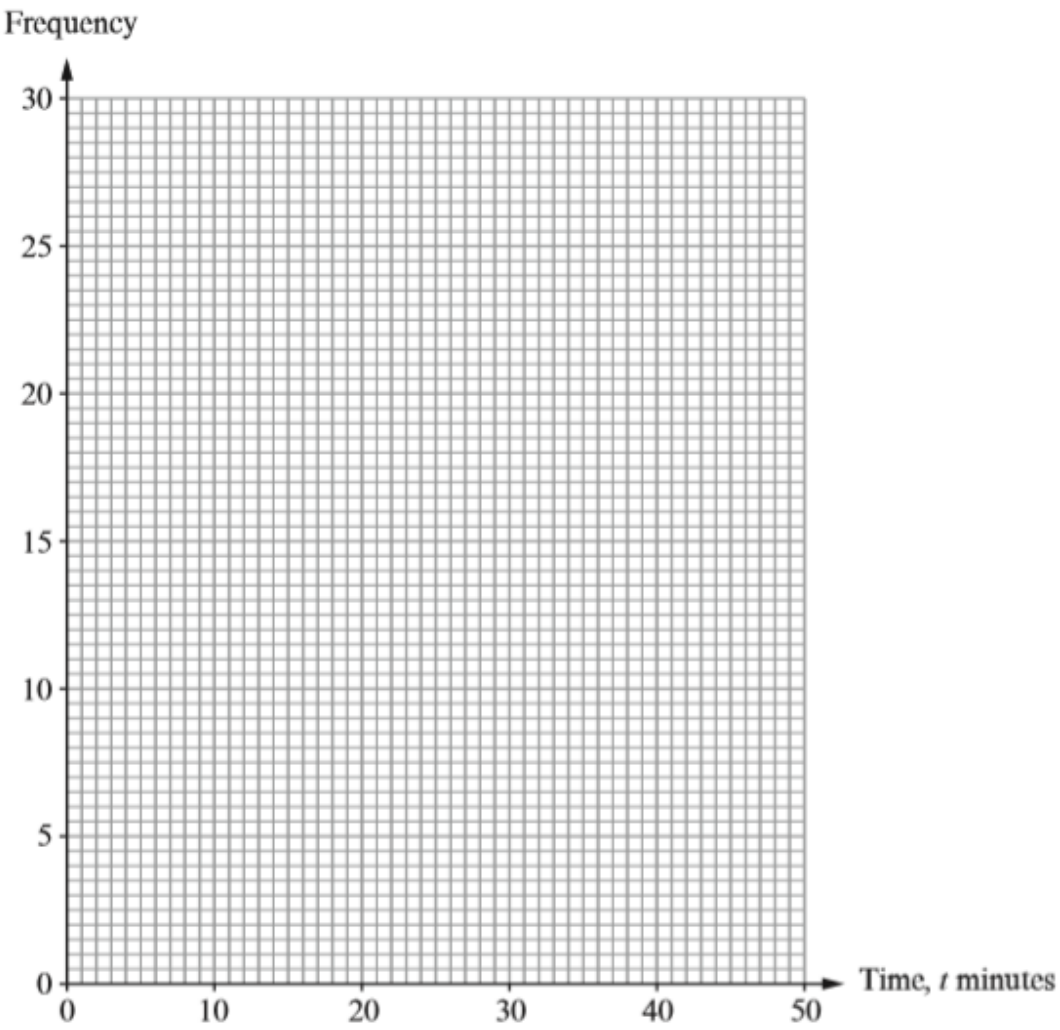

On the graph paper below, draw a frequency polygon for this data.

(ii) Using the table, give the class interval which contains the median time taken.

.....

[3]