MATHSDIY

GCSE TOPIC BOOKLET
SCALE DRAWING

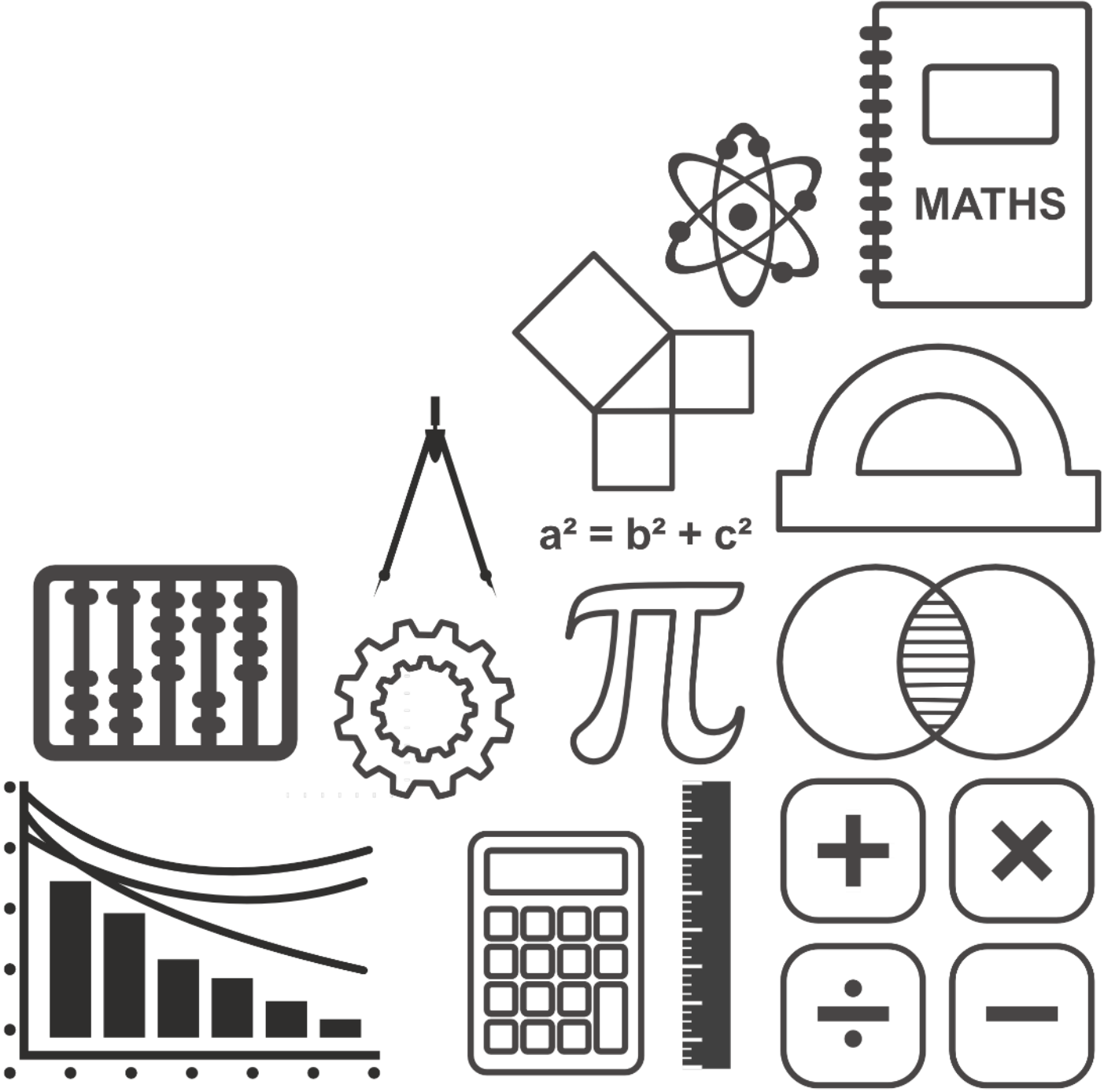

1.

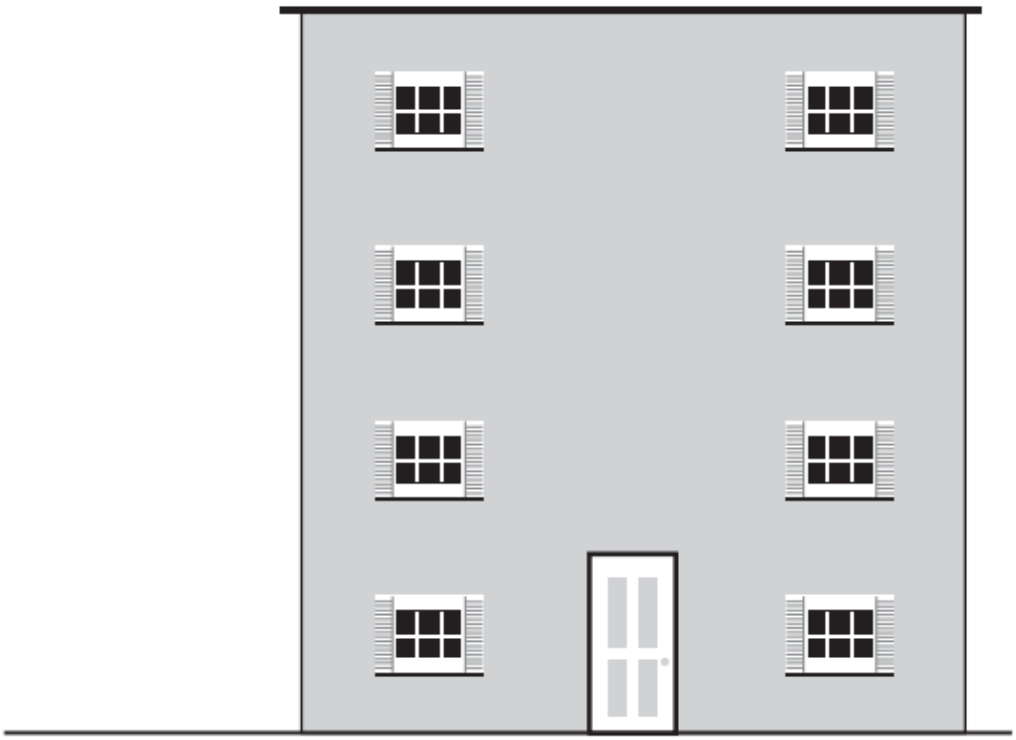

The above picture shows a building.

Write down an **estimate** for the **actual height** of the door. .....

Using this estimate for the height of the door, estimate the **actual height** of the building.

You must show all your working.

.....

.....

.....

.....

.....

.....

.....

.....

[4]

2.

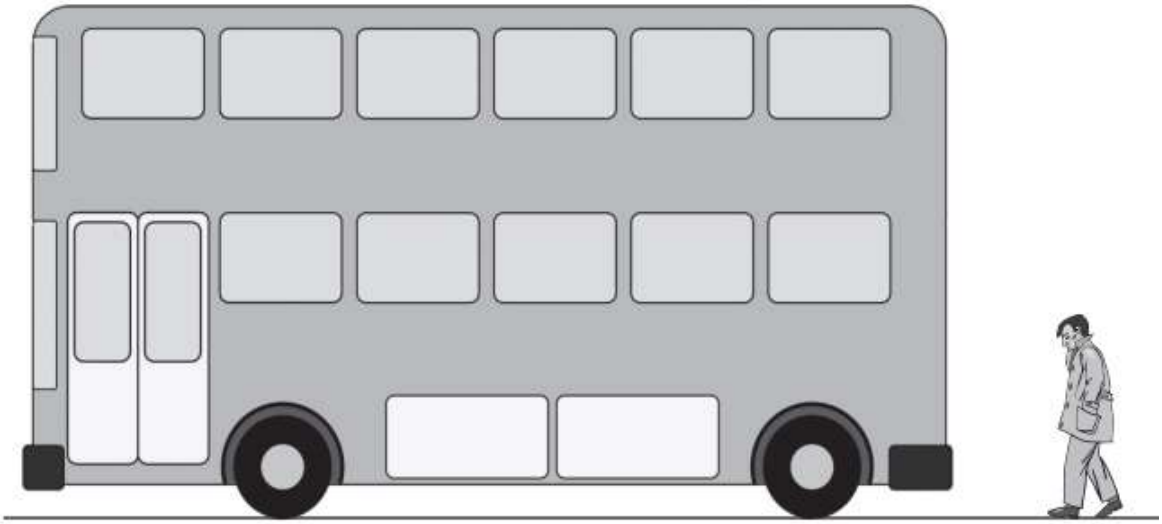

The above diagram shows a bus and a man.

Write down an **estimate** for the **actual height** of the man. .....

Using this estimate for the height of the man, estimate the **actual height** of the top of the bus above ground level. [4]

.....

.....

.....

.....

.....

.....

.....

.....

(4)

3.

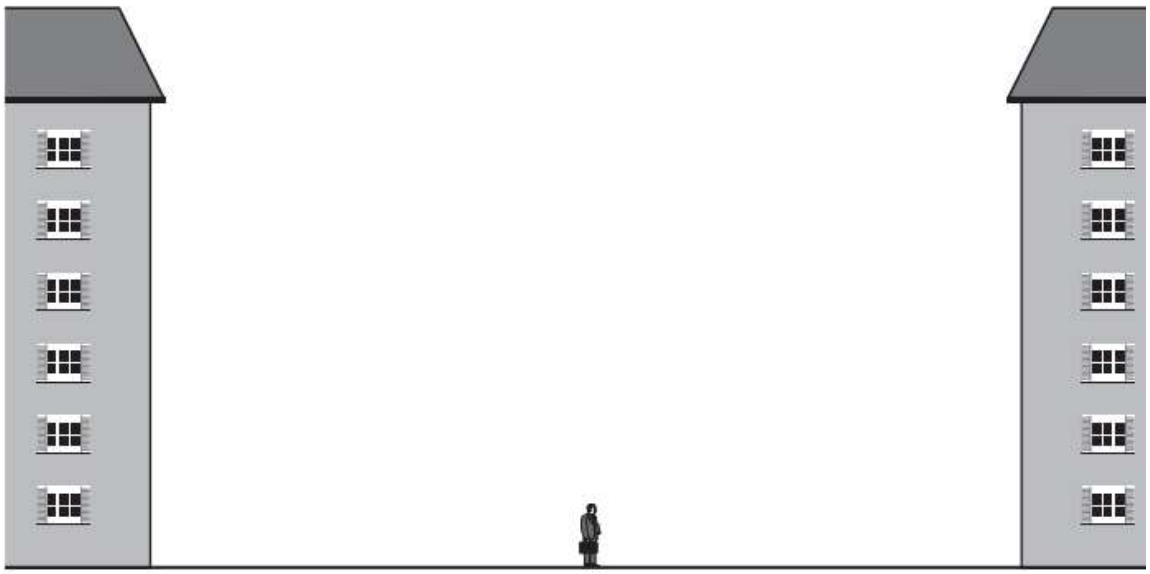

The above picture shows a man standing between two buildings.

Write down an **estimate** for the **actual height** of the man. .....

Using this estimate for the height of the man, estimate the **actual distance between the two buildings**.

You must show all your working.

.....

.....

.....

.....

.....

.....

(4)

4.

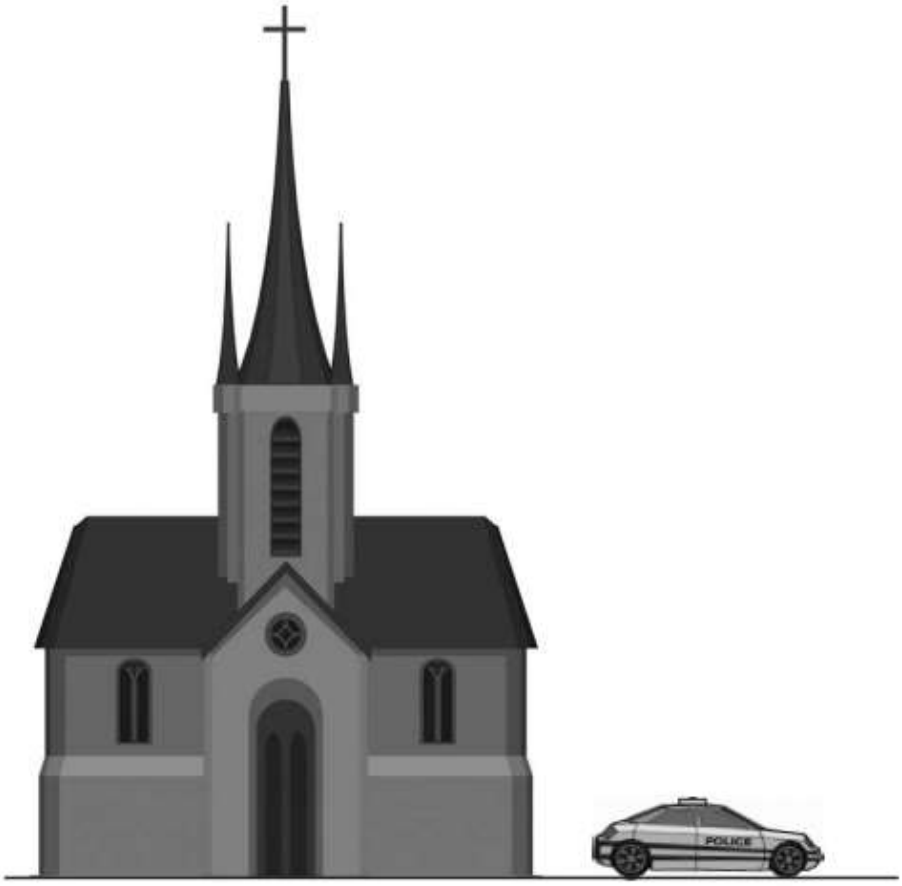

The above picture shows a police car next to a church.

Write down an **estimate** for the **actual height** of the car. .....

Using this estimate for the height of the car, estimate the **actual height** of the top of the cross on the church above ground level.

.....

.....

.....

.....

.....

.....

(4)

5.

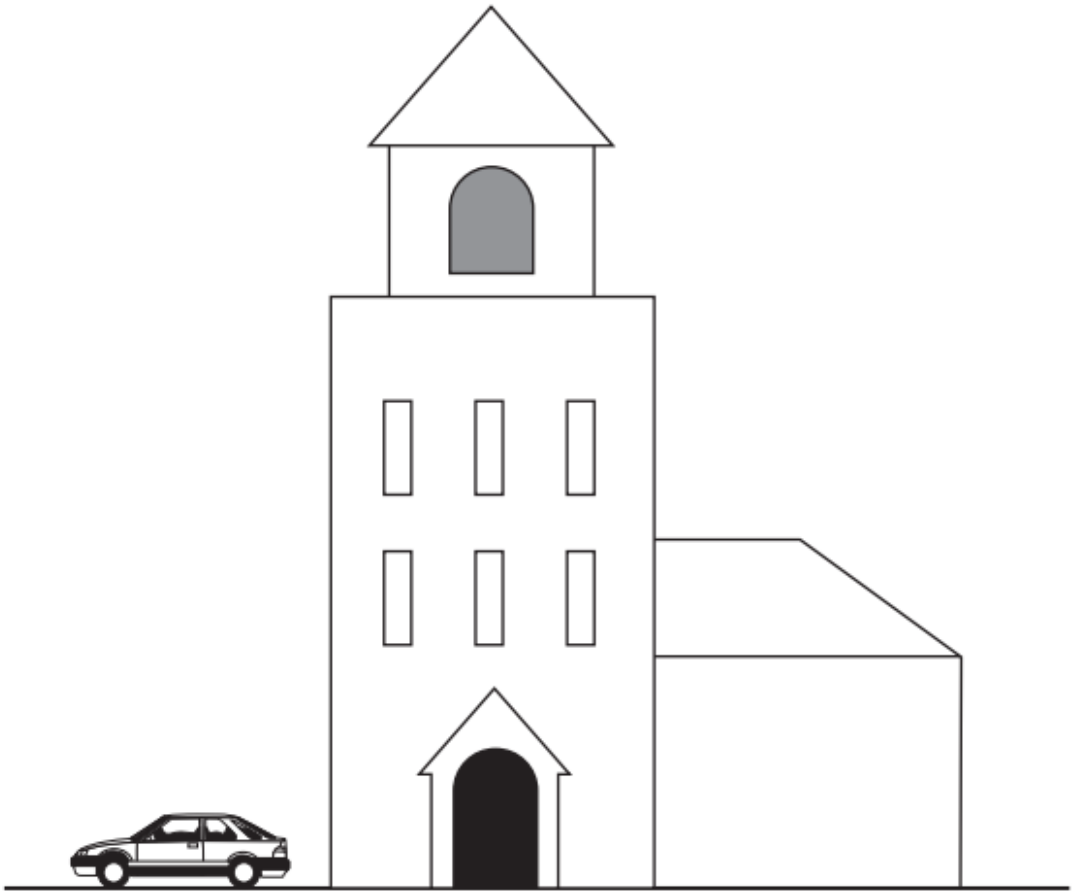

The above picture shows a car in front of a church.

Write down an **estimate** for the **actual height** of the car. .....

Using this estimate for the height of the car, estimate the **actual height** of the top of the church above ground level.

.....

.....

.....

.....

.....

.....

(4)